# Math Exercise

## SNAKES, SKIP COUNTING, & MISSING NUMBERS

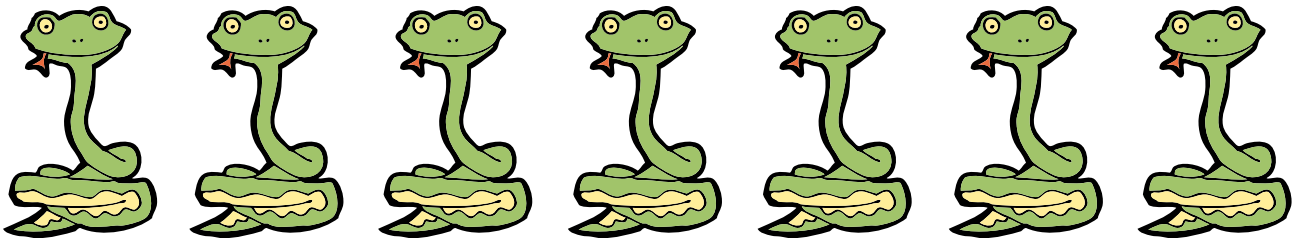

The snakes are missing some numbers! Fill in the blanks with the correct answer. Make sure you count by 2s, 3s, 5s, and 10s.

2 _____ 6 _____ _____ 12 _____

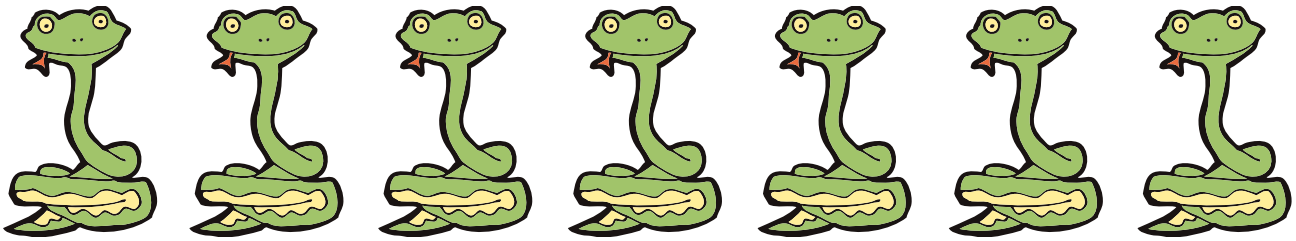

3 _____

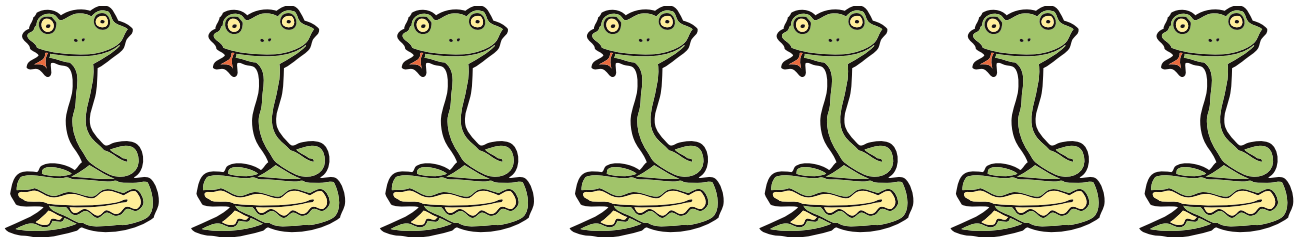

_____ 12 _____ 18 _____

_____ 10 _____

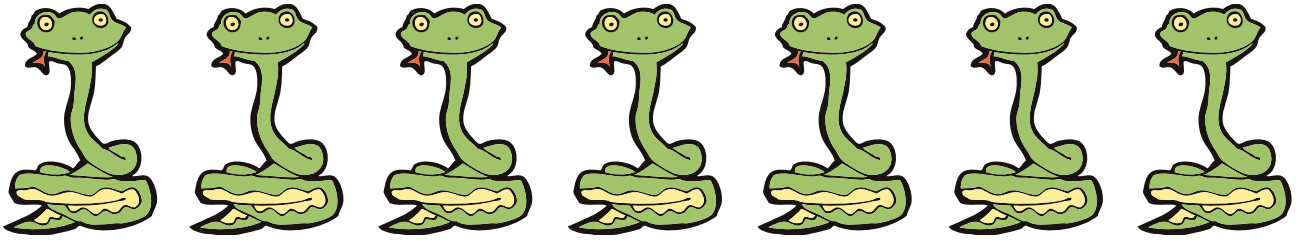

20 _____ _____ 35

_____ _____ _____ 40 _____ 60 _____