CHEM 8410_6410_4410 – Organic Synthesis

THE UNIVERSITY OF TOLEDO 1872

Quiz #1 of 5 10 PTS

Instructor:	Prof. Andreana
Room #:	FH 2030

Your Name: _____

Student Number: _____

1)

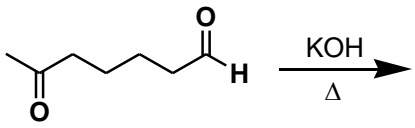

Identify the intramolecular products from the reaction of the following dicarbonyl compound treated with base & heat. **3 PTS** (1 point for each answer provided)

ANSWER:

2)

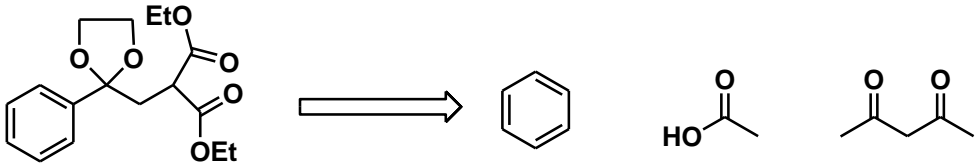

You are now becoming a synthetic chemist and are being asked to synthesize target molecule **A** from the starting materials given. **3 PTS**

A

ANSWER:

3)

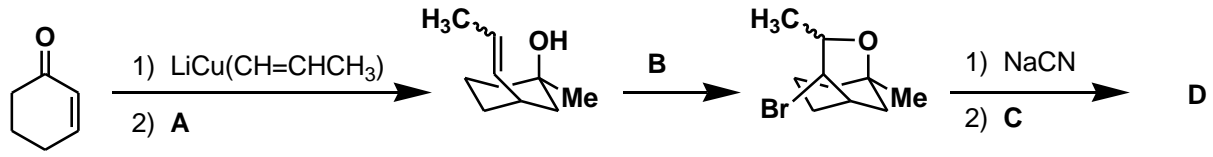

Provide the missing reagents/structures for the "roadmap" below. (**A** = reagent, **B** = reagent, **C** = reagent, **D** = structure). Structure **D** contains a carboxylic acid. **4 PTS**

ANSWER: