CHEM 8410_6410_4410 – Organic Synthesis

THE UNIVERSITY OF TOLEDO 1872

Quiz #2 of 5 **10 PTS**

Your Name: _____

Instructor:	Prof. Andreana
Room #:	BO 2059

Please Circle the Correct Letter. 2 PTS/Question

1. What is the product of the following reaction?

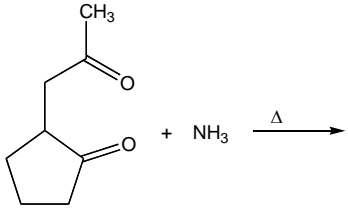

A)

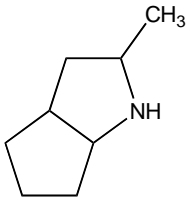

B)

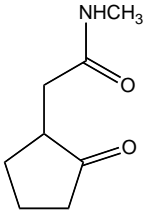

C)

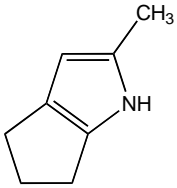

D)

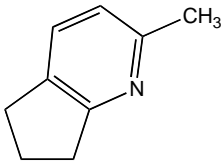

E) none of the above

2.

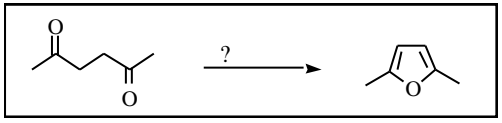

Which reagent might convert 2,5-hexanedione to 2,5-dimethylfuran?

A) P_2O_5
B) $NaBH_4$, CH_3OH
C) Na, EtOH
D) NaOH, heat
E) H_2, Pt

3. What would you expect to result from the following reaction?

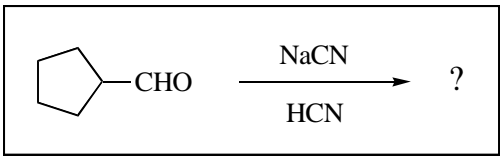

A)

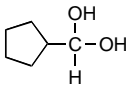

B)

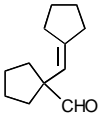

C)

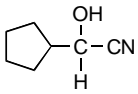

D)

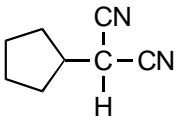

E)

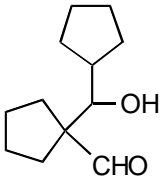

4. Predict the product of the following reaction:

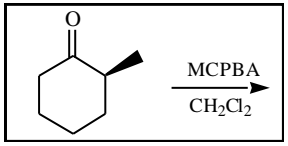

A)

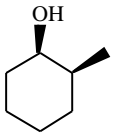

B)

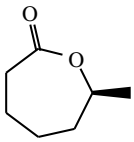

C)

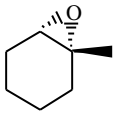

D)

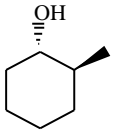

E)

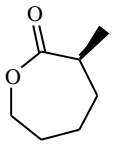

5. What product do you expect from the following reaction?

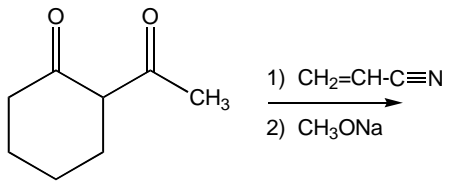

A)

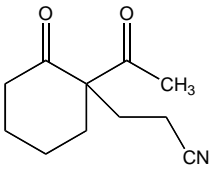

B)

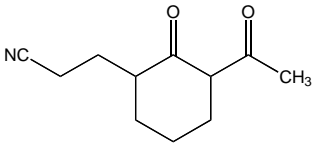

C)

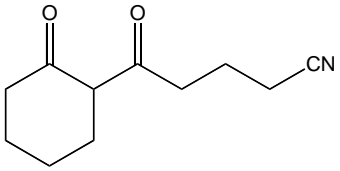

D)

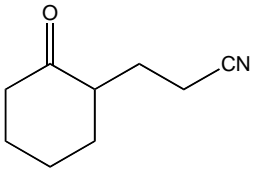

E)

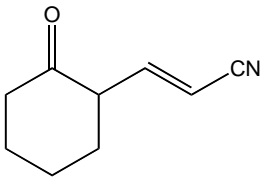

Answer Key

1. C
2. A
3. C
4. B
5. A